centre de développement pédagogique
pour la formation générale en science et technologie

MEASUREMENT, DRAWING AND SQUARING

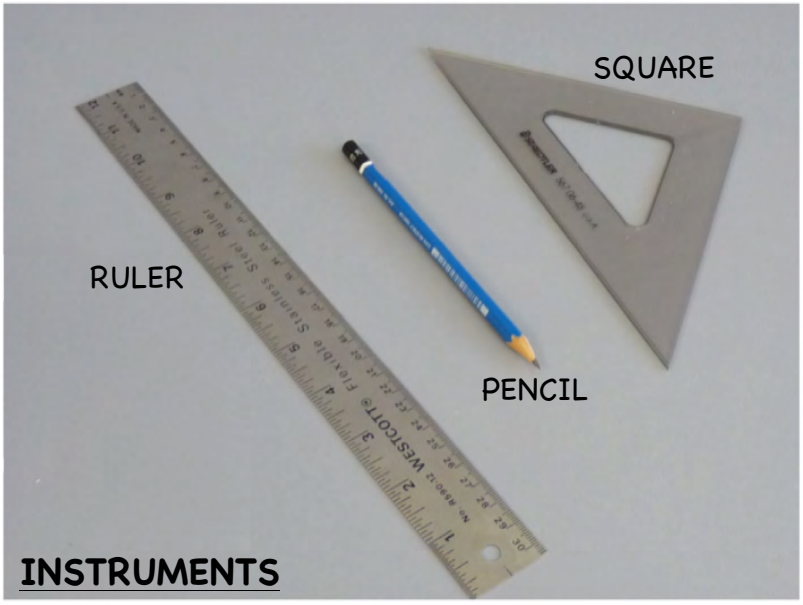

Mark the length of the segment.

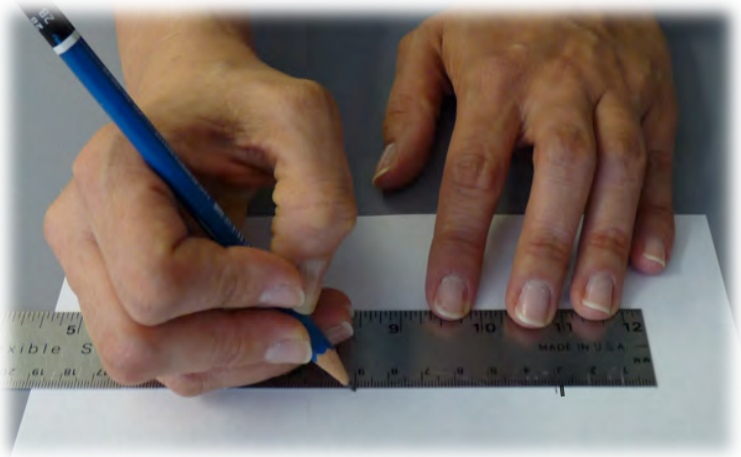

Draw the line while holding the ruler.

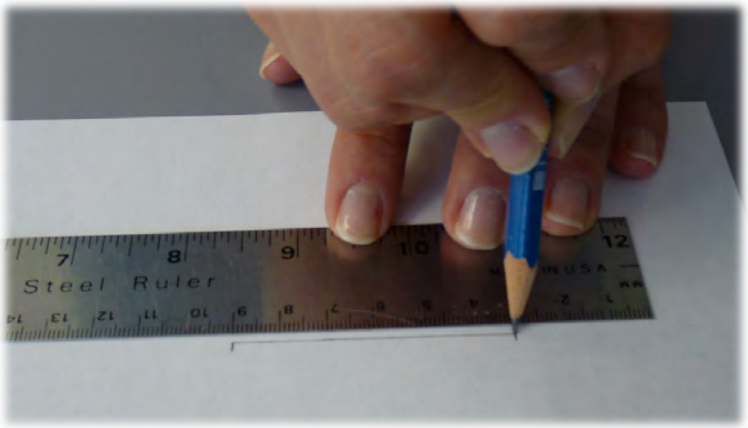

MEASUREMENT, DRAWING AND SQUARING

(continued)

Place the square on the ruler.

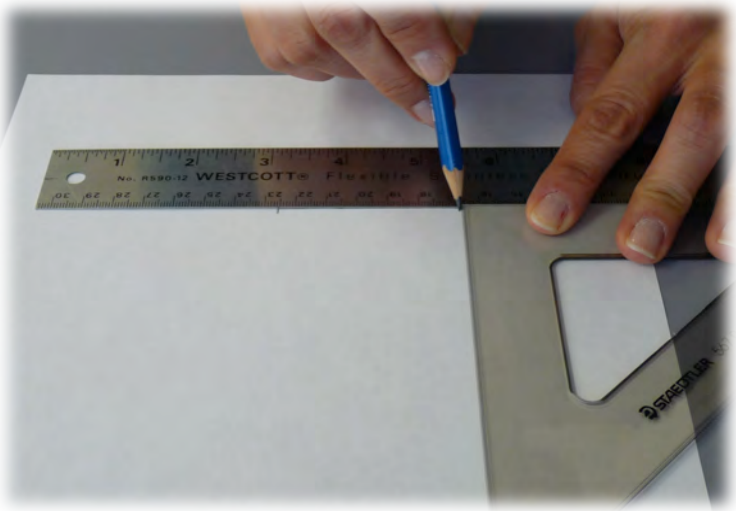

Draw the perpendicular line.

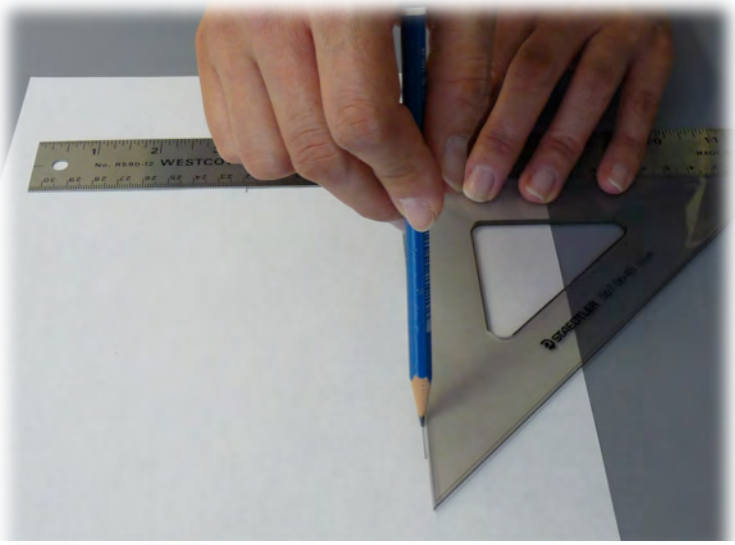

Drawing the segments for the right angle is finished.

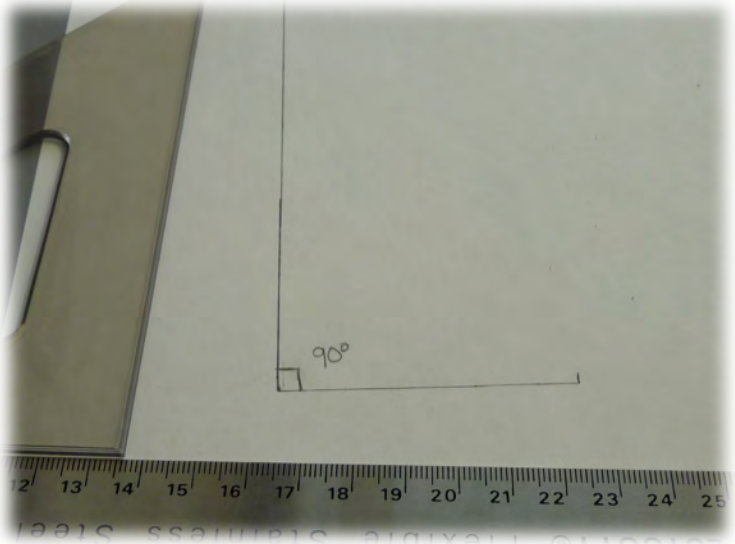