QUESTIONNAIRE : THE FORK

Answer questions 1 to 13 with reference to drawing #2

1) What differences are there between the sub-assembly drawing and the detailed drawing of the fork?

_____

_____

_____

_____

2)

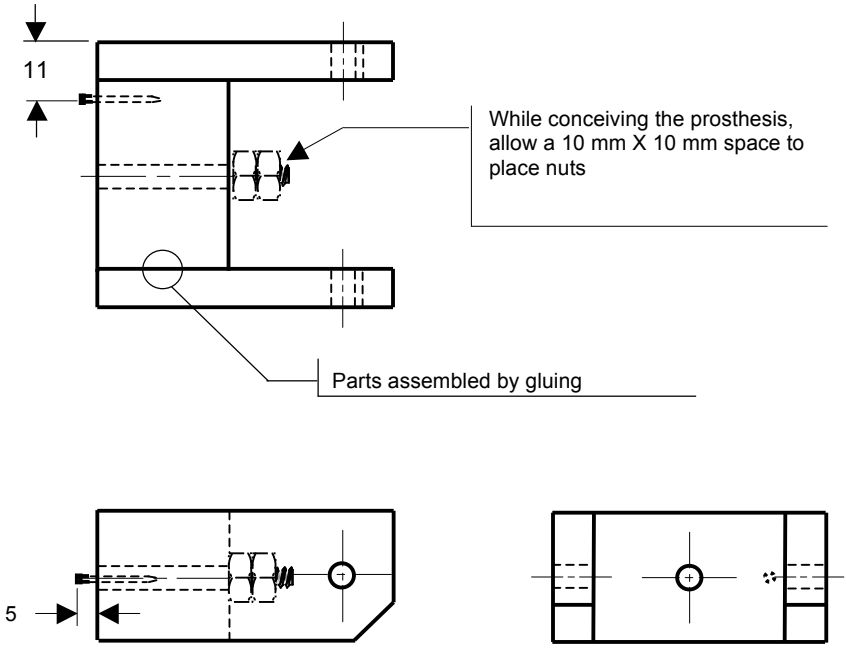

In the drawing below, colour the lines as follows:

- …hidden features lines in orange
- …extension lines in red
- …dimension lines in blue
- …axis lines in green
- …leader lines in

3) In the above drawing, what type of drawing is used to represent the fork?

_____

4) The placement of these different views tells us something about their name. With reference to drawing #2, give the names of each of these views.

a)_____

b)_____

c)_____

5) Why are only two views used to show the fork arm?

_____

_____

6) How many holes are there in the fork?_____

7) What is the purpose of the nail?_____

8) What information allows us to locate the nail that serves as a butt?

_____

9) How are parts 7 and 8 affixed?

_____

10) What thickness of pine slat is used to make the fork arm?

_____

11) Which dimensions allow us to find the placement of the hole of 4.5 ∅?

_____

12) Complete the table below, indicating the location number, the name and the quantity of parts that corresponds to the parts of the fork.

Loc.	Fork	No.